



Write the correct math equations from the bottom of the page in the boxes.




[Empty dashed box for equation]




[Empty dashed box for equation]



[Empty dashed box for equation]



[Empty dashed box for equation]



[Empty dashed box for equation]



[Empty dashed box for equation]

- $3+3=6$
- $3+3=6$
- $2+4=6$
- $4+2=6$
- $1+5=6$
- $5+1=6$